Subtracting Fractions on a Number Line

Draw hops on each number line and complete the subtraction sentence.

1)

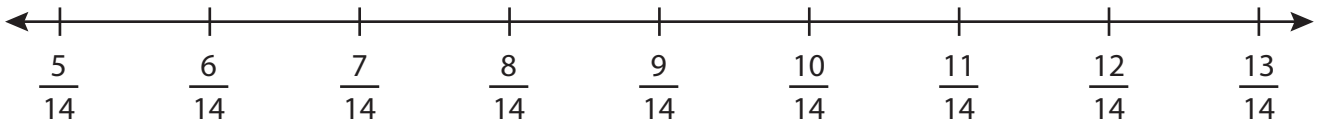

$\frac{13}{14} - \frac{8}{14} =$ _____

2)

3)

4)

Preview

Become a member to unlock unrestricted access to both printable and online worksheets.

www.tutoringhour.com

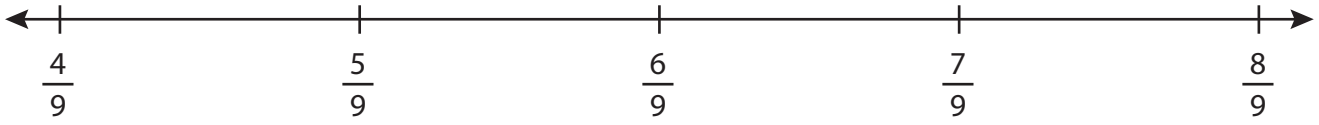

5)

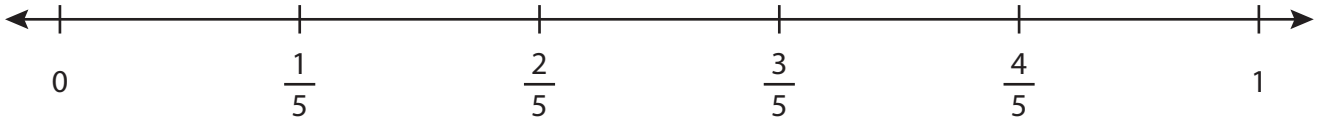

$\frac{4}{5} - \frac{3}{5} =$ _____