Composing and Decomposing 2D Figures | MCQ

1)

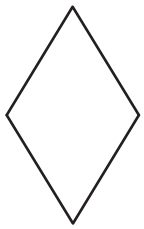

Choose the pair of 2D shapes the given figure can be decomposed into.

i) 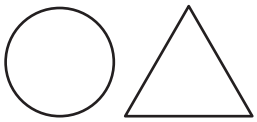

ii) 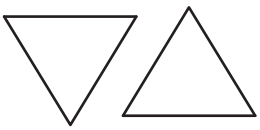

iii) 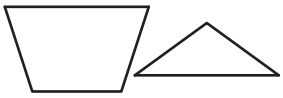

2) Choose the pair of 2D shapes the given figure can be decomposed into.

Preview

Become a member to unlock unrestricted access to both printable and online worksheets.

www.tutoringhour.com

3) C

4) C

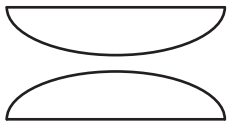

i) 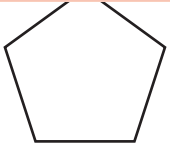

ii) 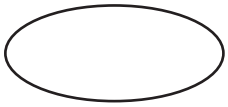

iii) 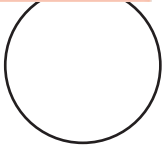

5)

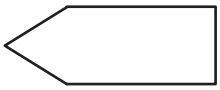

Choose the pair of 2D shapes the given figure can be decomposed into.

i) 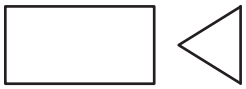

ii) 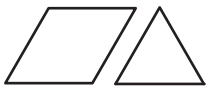

iii) 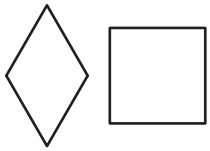