Identifying Open and Closed Shapes

A) Write whether the given shapes are closed or open.

1)

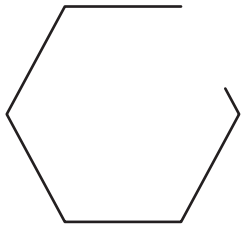

_____

2)

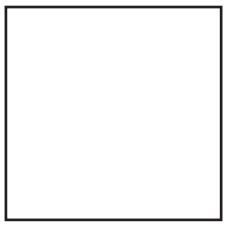

_____

3)

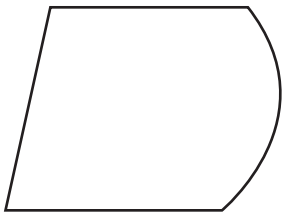

_____

4)

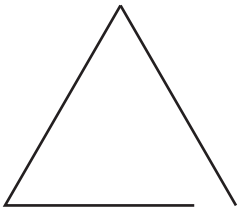

_____

5)

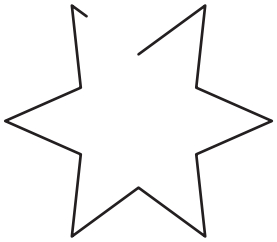

_____

6)

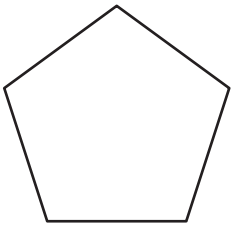

_____

B) Identify the shapes and check "closed" or "open" as appropriate.

a)

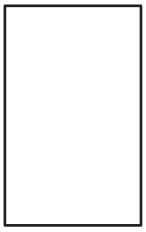

☐ Closed

☐ Open

b)

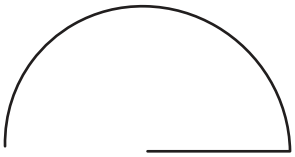

☐ Closed

☐ Open

c)

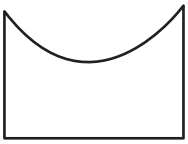

☐ Closed

☐ Open