Number Line Addition | 0 - 10

Identify the correct addition sentence for each number line.

1)

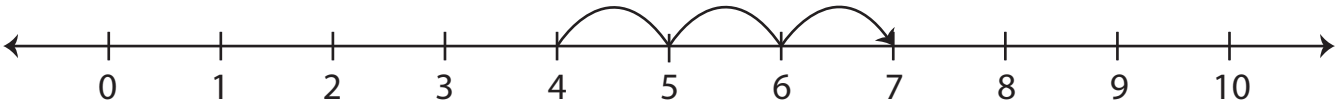

a) 4 + 2 = 6 b) 5 + 2 = 7 c) 3 + 3 = 6 d) 4 + 3 = 7

2)

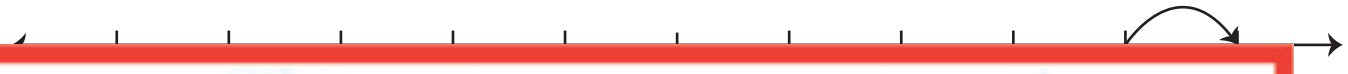

= 9

3)

= 4

4)

= 7

Preview

Become a member to unlock unrestricted access to both printable and online worksheets.

www.tutoringhour.com

5)

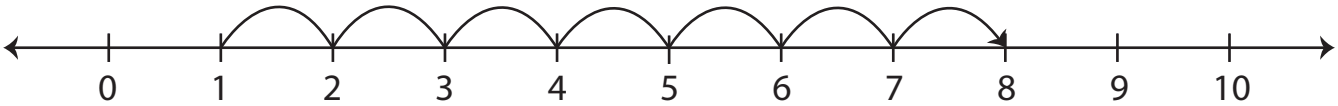

a) 8 + 1 = 9 b) 1 + 7 = 8 c) 4 + 4 = 8 d) 0 + 8 = 8

6)

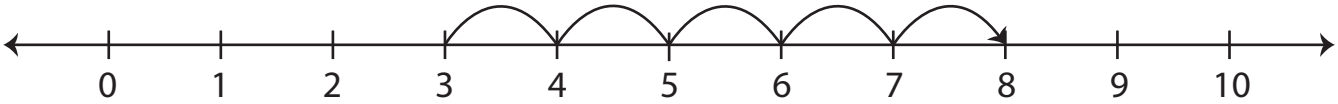

a) 2 + 4 = 6 b) 3 + 6 = 9 c) 3 + 5 = 8 d) 1 + 5 = 6