Number Line Addition | 0 - 10

Complete the addition sentence that describes each model.

1)

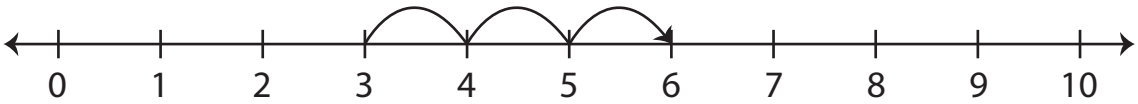

3 + ____ = 6

2)

3)

4)

Preview

Become a member to unlock unrestricted access to both printable and online worksheets.

www.tutoringhour.com

5)

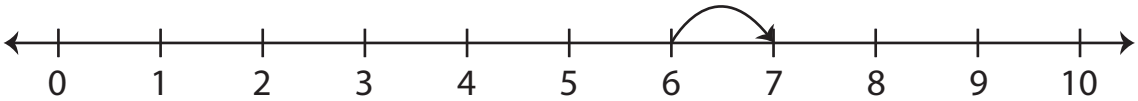

____ + 1 = 7

6)

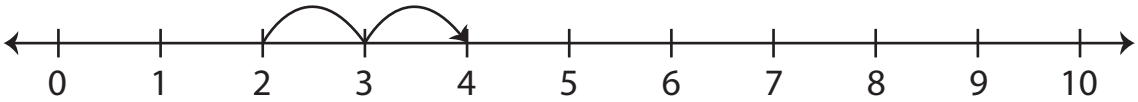

2 + ____ = 4