Number Line Addition | 0 - 10

Write the addition sentence that describes each model.

1)

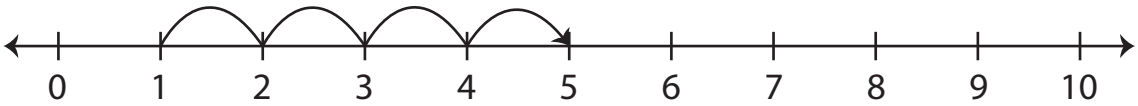

____ + ____ = ____

2)

3)

4)

Preview

Become a member to unlock unrestricted access to both printable and online worksheets.

www.tutoringhour.com

5)

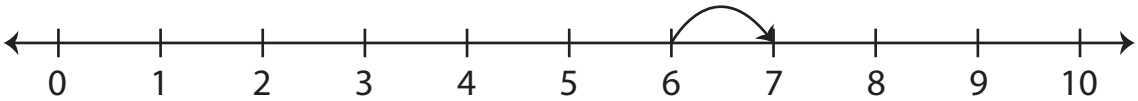

____ + ____ = ____

6)

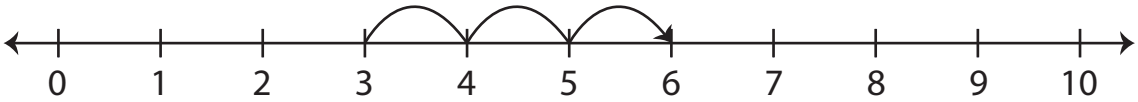

____ + ____ = ____