Addition within 20

Count the pictures and write the sum.

1)

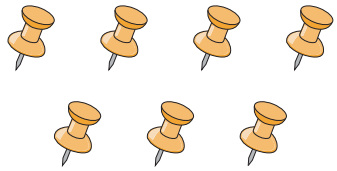

+

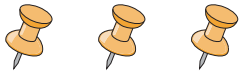

= _____

2)

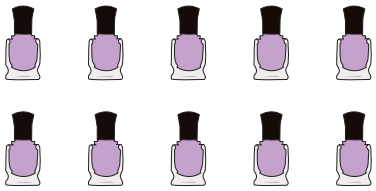

+

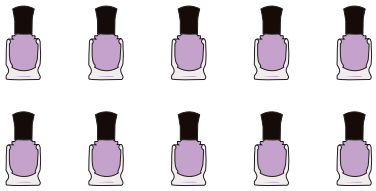

= _____

3)

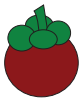

+

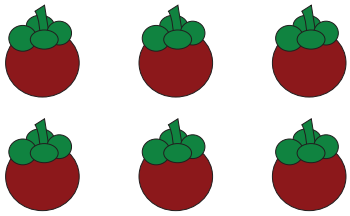

= _____

4)

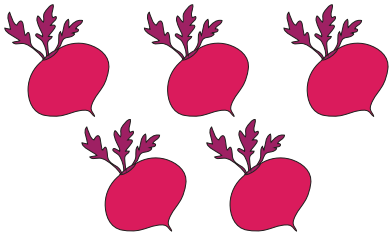

+

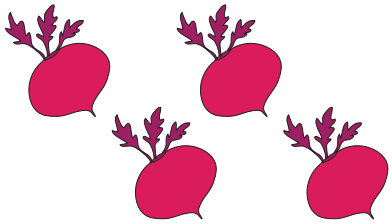

= _____

5)

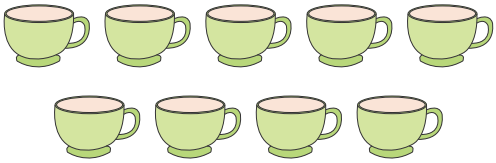

+

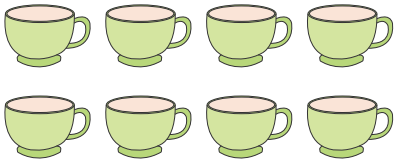

= _____