Measuring Angles | 5° Increments

Measure each angle using a protractor.

1)

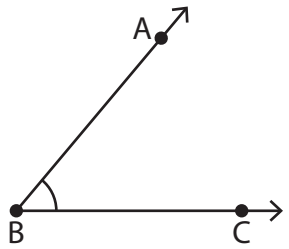

m∠ABC = _____

2)

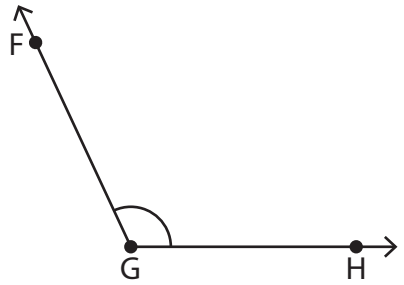

m∠FGH = _____

3)

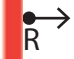

5)

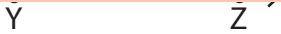

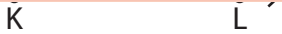

m∠XYZ = _____

m∠JKL = _____

Preview

Become a member to unlock unrestricted access to both printable and online worksheets.

www.tutoringhour.com

7)

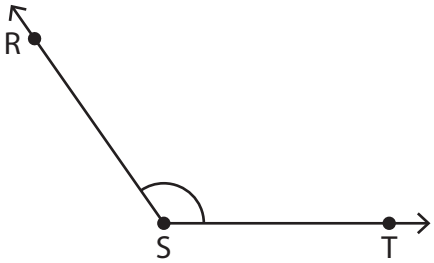

m∠RST = _____

8)

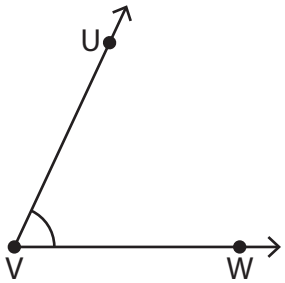

m∠UVW = _____