Measuring Angles

Measure each angle using a protractor.

1)

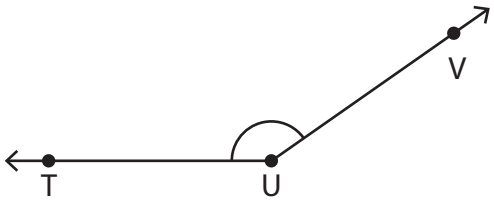

m∠TUV = _____

2)

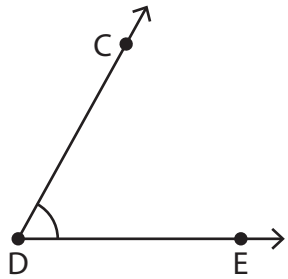

m∠CDE = _____

3)

5)

Preview

Become a member to unlock unrestricted access to both printable and online worksheets.

www.tutoringhour.com

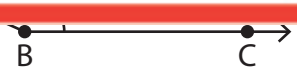

m∠ABC = _____

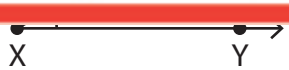

m∠WXY = _____

7)

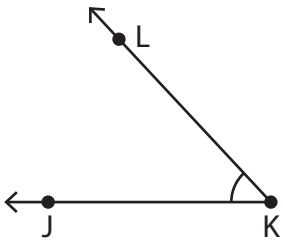

m∠JKL = _____

8)

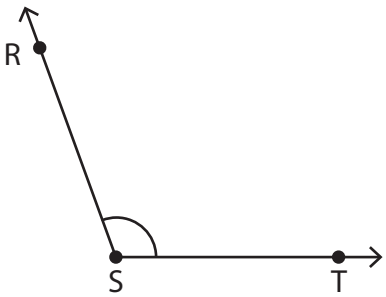

m∠RST = _____