Measuring Angles

Measure each angle using a protractor.

1)

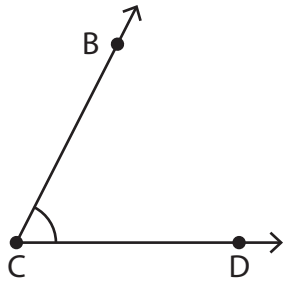

m∠BCD = _____

2)

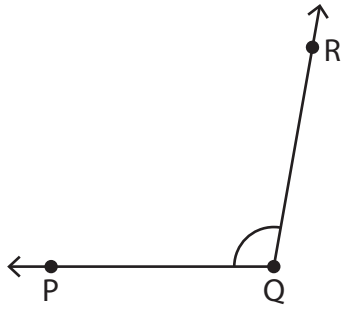

m∠PQR = _____

3)

5)

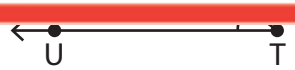

m∠STU = _____

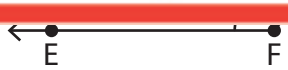

m∠EFG = _____

7)

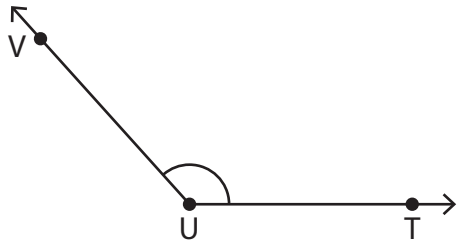

m∠TUV = _____

8)

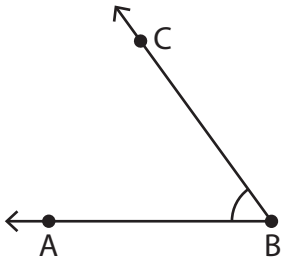

m∠ABC = _____

Preview

Become a member to unlock unrestricted access to both printable and online worksheets.

www.tutoringhour.com