Measuring Reflex Angles

Find the measure of the reflex angle in each figure using a protractor.

1)

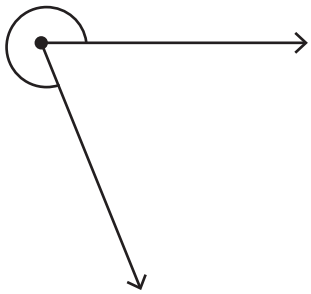

2)

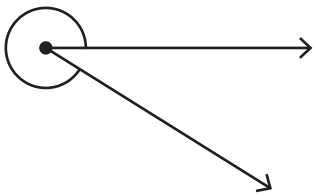

3)

Preview

Become a member to unlock unrestricted access to both printable and online worksheets.

www.tutoringhour.com

5)

7)

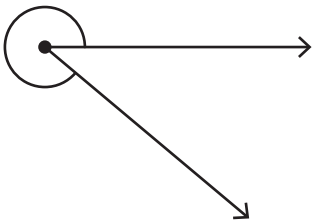

8)

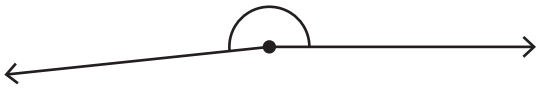