Measuring Angles

Find the measure of each indicated angle using a protractor.

1)

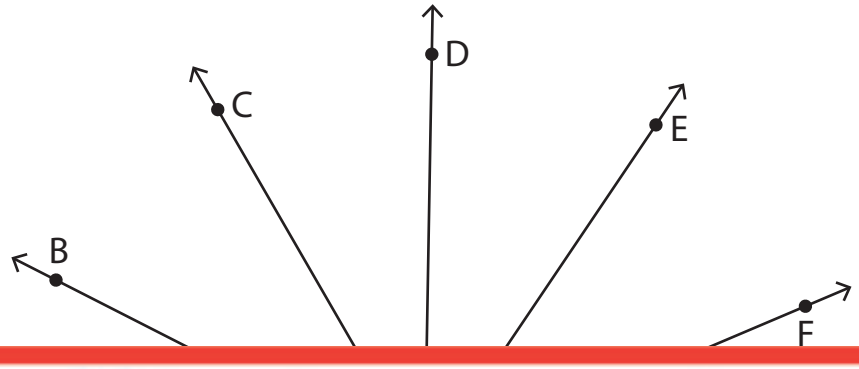

Preview

Become a member to unlock unrestricted access to both printable and online worksheets.

www.tutoringhour.com

2)

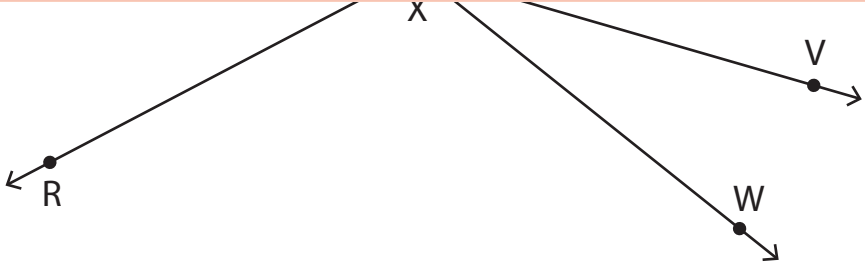

a) m∠SXR = _____

b) m∠RXT = _____

c) m∠TXW = _____

d) m∠UXV = _____

e) m∠RXV = _____

f) m∠SXU = _____