Measuring Angles | 1° Increments

Measure each angle using a protractor.

1)

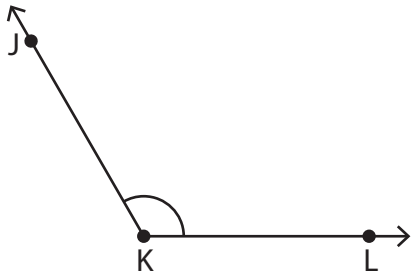

m∠JKL = _____

2)

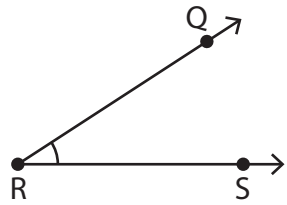

m∠QRS = _____

3)

5)

Preview

Become a member to unlock unrestricted access to both printable and online worksheets.

www.tutoringhour.com

L M G H

m∠KLM = _____

m∠FGH = _____

7)

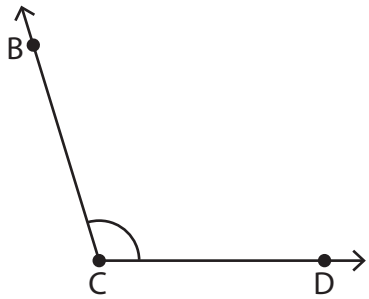

m∠BCD = _____

8)

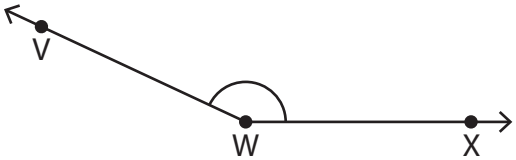

m∠VWX = _____