Measuring Angles | 1° Increments

Measure each angle using a protractor.

1)

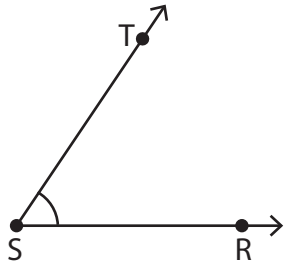

m∠RST = _____

2)

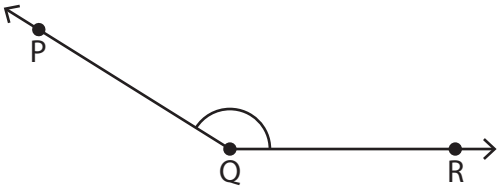

m∠PQR = _____

3)

Preview

Become a member to unlock unrestricted access to both printable and online worksheets.

www.tutoringhour.com

5)

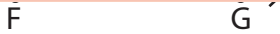

m∠EFG = _____

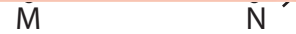

m∠LMN = _____

7)

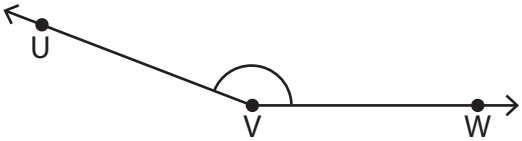

m∠UVW = _____

8)

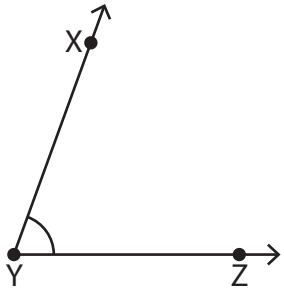

m∠XYZ = _____