Measuring Angles | Shapes

Find the measure of the indicated angle in each shape.

1)

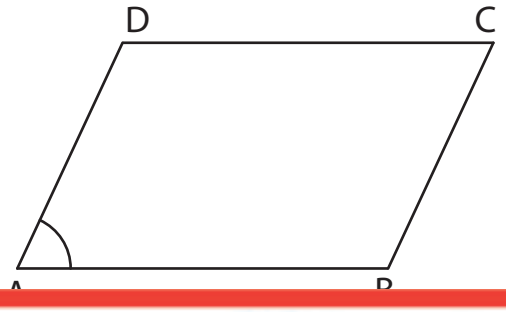

2)

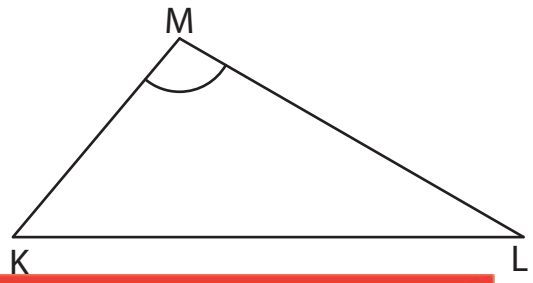

3)

Preview

Become a member to unlock unrestricted access to both printable and online worksheets.

www.tutoringhour.com

G

5)

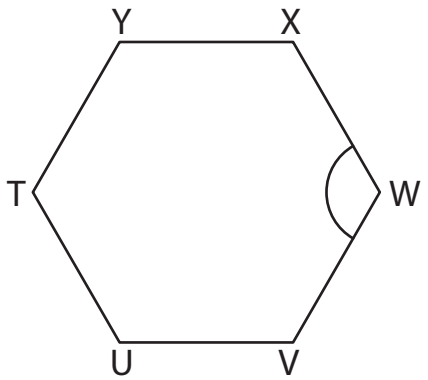

m∠VWX = _____

6)

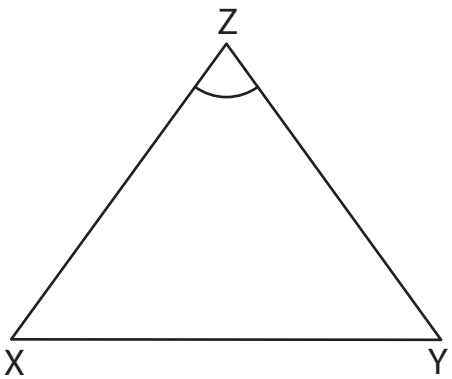

m∠XZY = _____