Pairs of Angles

In each figure, identify ∠1 and ∠2 as adjacent, vertical, or linear.

1)

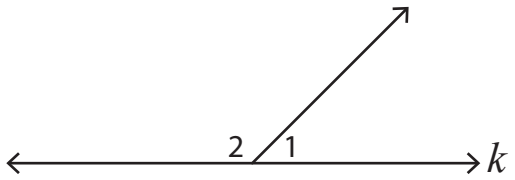

k is a straight line.

_____ .

2)

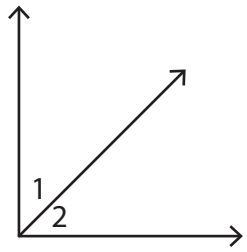

_____ .

3)

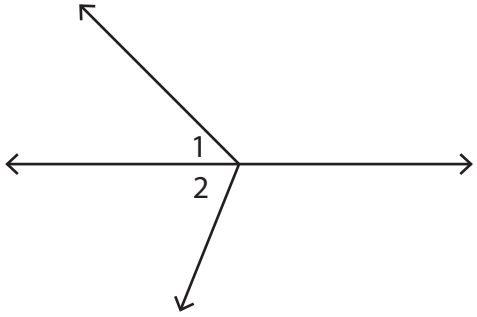

_____ .

4)

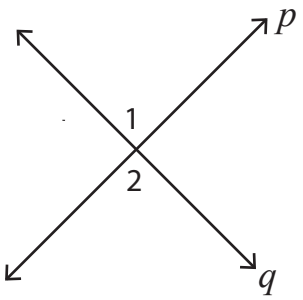

p and q are straight lines.

_____ .

5)

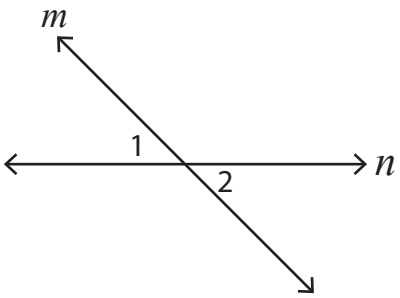

m and n are straight lines.

_____ .

6)

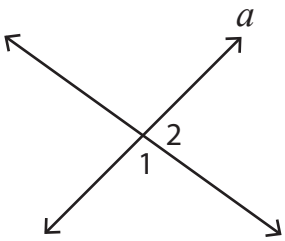

a is a straight line.

_____ .