Adjacent Angles

Find the measure of the indicated angle in each figure.

1)

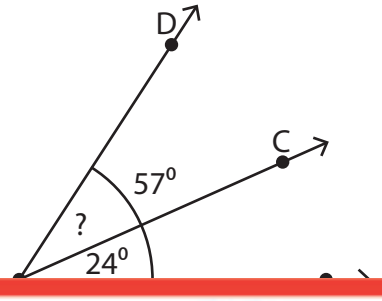

2)

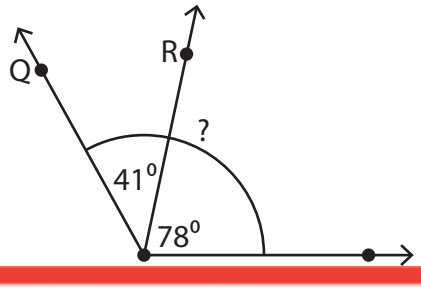

3)

Preview

Become a member to unlock unrestricted access to both printable and online worksheets.

www.tutoringhour.com

5)

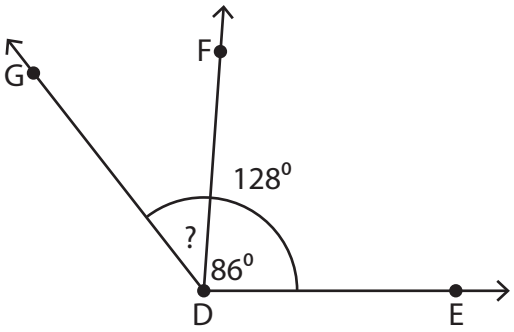

m∠FDG = _____

6)

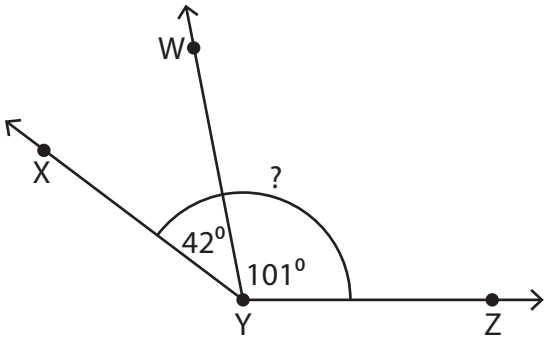

m∠XYZ = _____