Adjacent Angles

1)

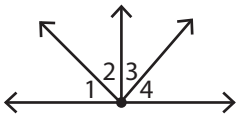

Which of the following pairs of angles is adjacent?

a) ∠1, ∠4 b) ∠2, ∠3 c) ∠1, ∠3 d) ∠2, ∠4

2) In which of the following figures are ∠3 and ∠4 not adjacent?

a

3) W

a

4) In

Preview

Become a member to unlock unrestricted access to both printable and online worksheets.

www.tutoringhour.com

a) 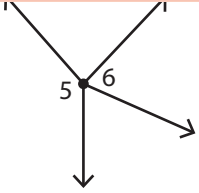

b) 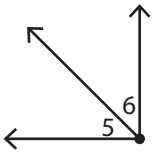

c) 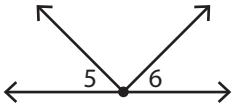

d) 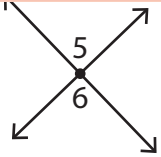

5)

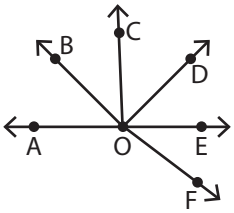

Which of the following angles is adjacent to ∠AOB?

a) ∠COD b) ∠DOE c) ∠BOC d) ∠EOF