Complementary & Supplementary Angles

Find the measures of the angles in each pair of complementary or supplementary angles.

1)

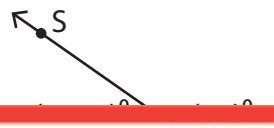

m∠ _____

2)

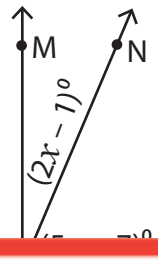

3)

m∠ _____

Preview

Become a member to unlock unrestricted access to both printable and online worksheets.

www.tutoringhour.com

5)

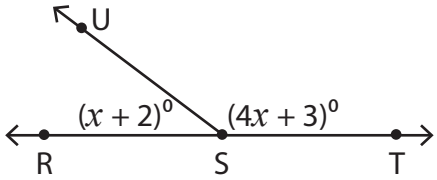

m∠UST = _____ , m∠USR = _____

6)

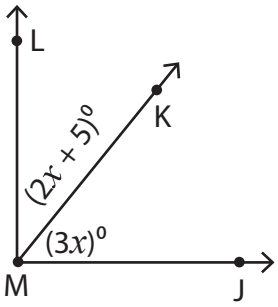

m∠LMK = _____ , m∠JMK = _____