Complementary & Supplementary Angles

1) Find the pair of angles that are supplementary.

a) $92^0, 54^0$ b) $22^0, 88^0$ c) $171^0, 23^0$ d) $164^0, 16^0$

2) Which of the following is a complement of 72^0?

a) 19^0 b) 28^0 c) 18^0 d) 21^0

3) Which pair of angles is not supplementary?

a) 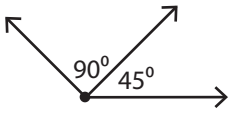

b) 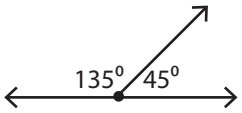

c) 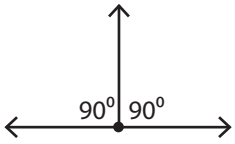

4) Find the pair of angles that are not complementary.

a) $14^0, 76^0$ b) $47^0, 43^0$ c) $81^0, 19^0$ d) $62^0, 28^0$

5) Which of the following is a pair of complementary angles?

a) 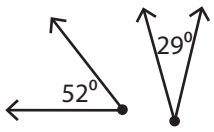

b) 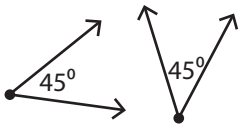

c) 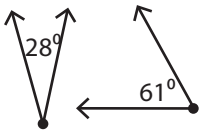

6) Which of the following is a supplement of 122^0?

a) 58^0 b) 38^0 c) 28^0 d) 48^0