Complementary Angles

Find the value of x in each pair of complementary angles.

1)

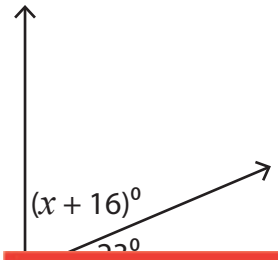

2)

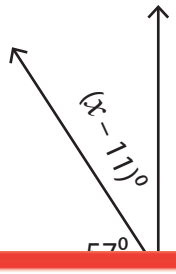

3)

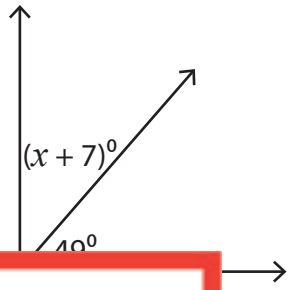

Preview

Become a member to unlock unrestricted access to both printable and online worksheets.

www.tutoringhour.com

4)

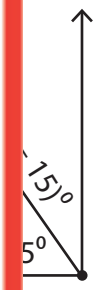

7)

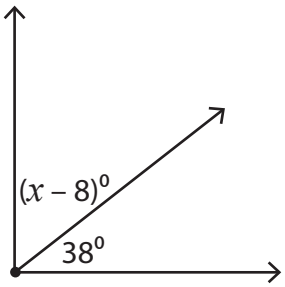

$x =$ _____

8)

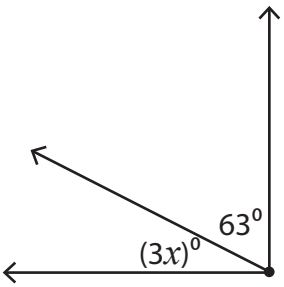

$x =$ _____

9)

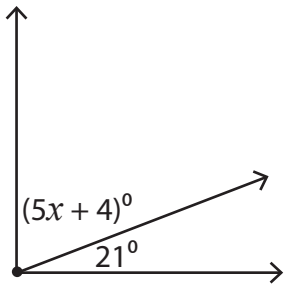

$x =$ _____