Pairs of Angles

Find the measure of the indicated angle in each figure.

1)

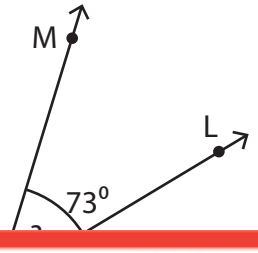

2)

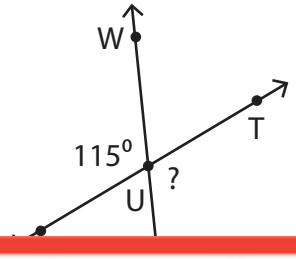

$\overleftrightarrow{ST}$ and $\overleftrightarrow{VW}$ are intersecting lines.

3)

Preview

Become a member to unlock unrestricted access to both printable and online worksheets.

www.tutoringhour.com

5)

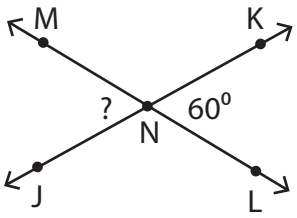

$\overleftrightarrow{JK}$ and $\overleftrightarrow{LM}$ are intersecting lines.

m∠JNM = _____

6)

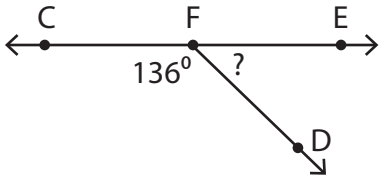

$\overleftrightarrow{CE}$ is a straight line.

m∠EFD = _____