Angles around a Point

Find the measure of the unknown angle in each figure.

1)

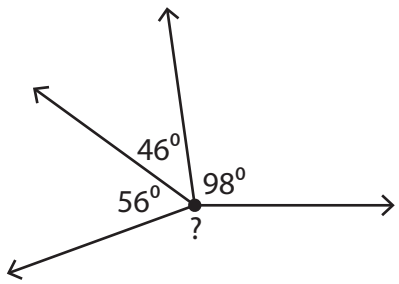

2)

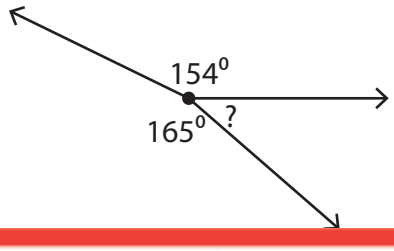

3)

Preview

Become a member to unlock unrestricted access to both printable and online worksheets.

www.tutoringhour.com

5)

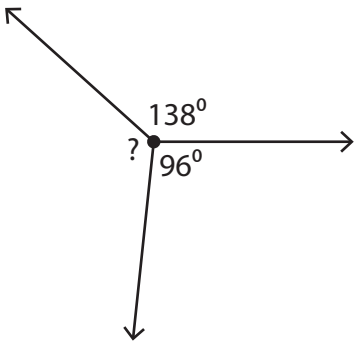

_____

6)

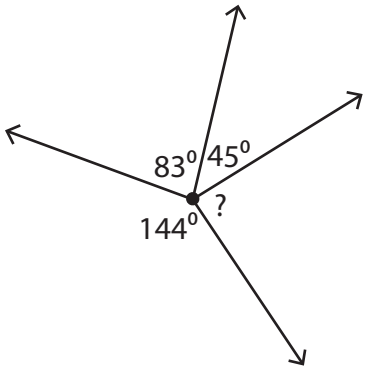

_____