Supplementary Angles

1) Which pair of angles is supplementary?

a) 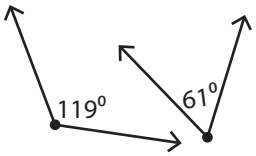

b) 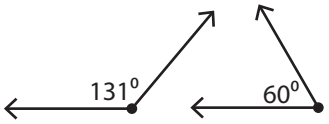

c) 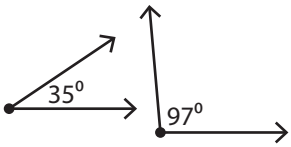

2) Fi

a

3) W

a

4) Fi

Preview

Become a member to unlock unrestricted access to both printable and online worksheets.

www.tutoringhour.com

a) $68^0, 112^0$ b) $93^0, 87^0$ c) $119^0, 43^0$ d) $39^0, 141^0$

5) Which of the following is a supplement of 137^0?

a) 34^0 b) 43^0 c) 51^0 d) 62^0