Supplementary Angles

Determine the measure of the unknown angle in each pair of supplementary angles.

1)

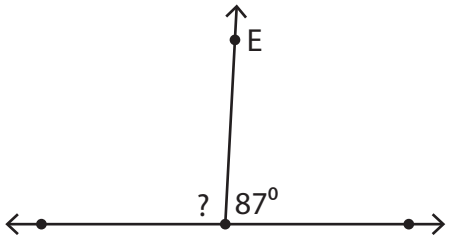

2)

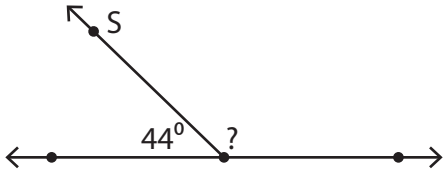

3)

Preview

Become a member to unlock unrestricted access to both printable and online worksheets.

www.tutoringhour.com

5)

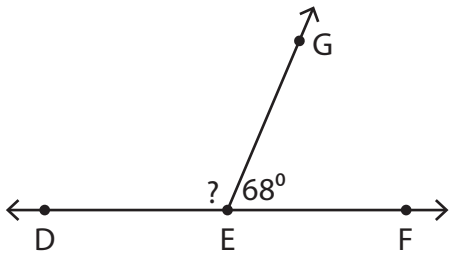

m∠DEG = _____

6)

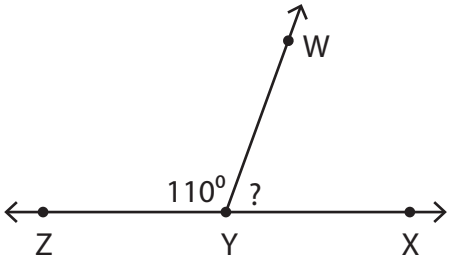

m∠WYX = _____