Vertical Angles

Find the value of x in each pair of vertically opposite angles.

1)

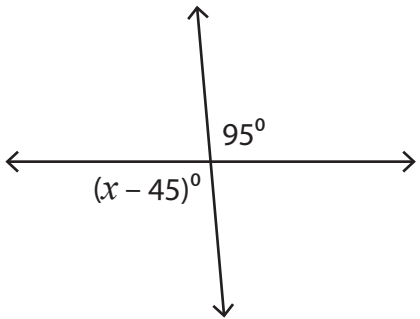

2)

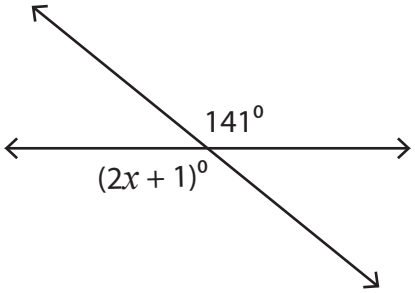

3)

Preview

Become a member to unlock unrestricted access to both printable and online worksheets.

www.tutoringhour.com

5)

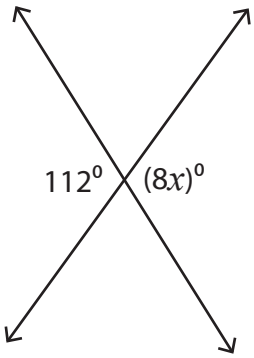

$x =$ _____

6)

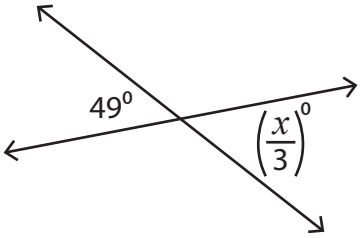

$x =$ _____