Vertical Angles

Find the measure of the unknown angle in each figure, where l and m are intersecting lines.

1)

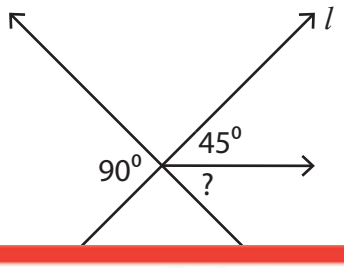

2)

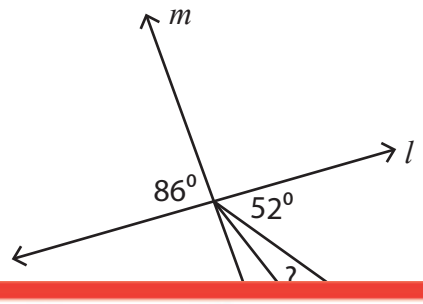

Preview

Become a member to unlock unrestricted access to both printable and online worksheets.

www.tutoringhour.com

3)

5)

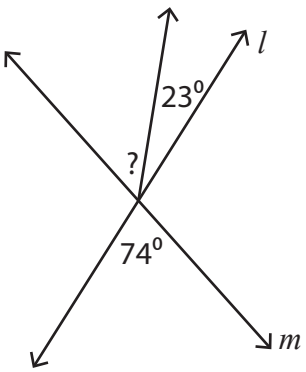

6)

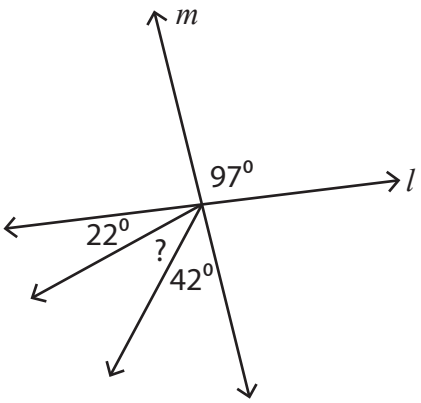