Naming Angles

Name each angle using all three points.

1)

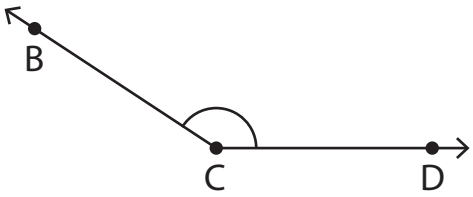

2)

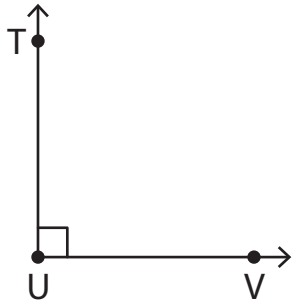

3)

5)

Preview

Become a member to unlock unrestricted access to both printable and online worksheets.

www.tutoringhour.com

X W M L

7)

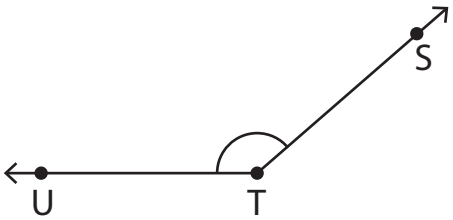

8)

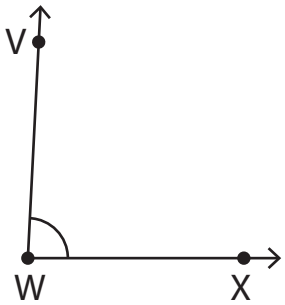