Corresponding Angles

Find the value of x in each figure below where two parallel lines are cut by a transversal.

1)

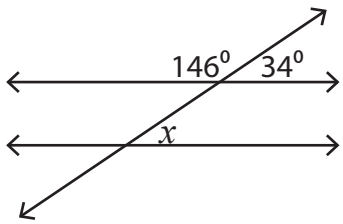

$x =$ _____

2)

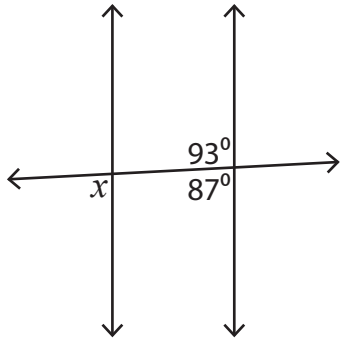

$x =$ _____

3)

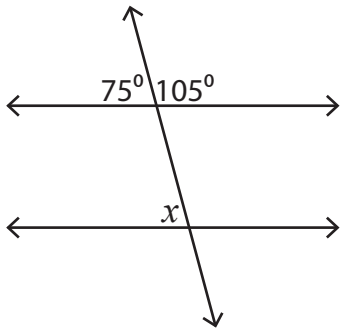

$x =$ _____

4)

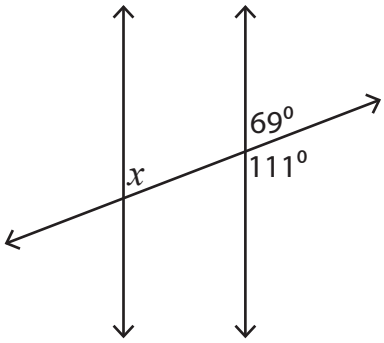

$x =$ _____

5)

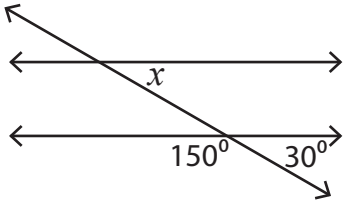

$x =$ _____

6)

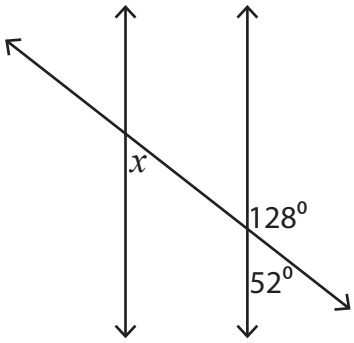

$x =$ _____

7)

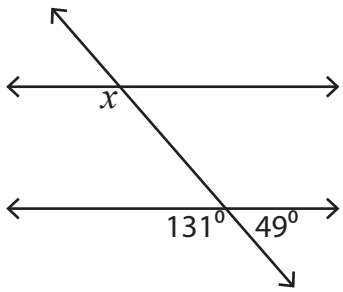

$x =$ _____

8)

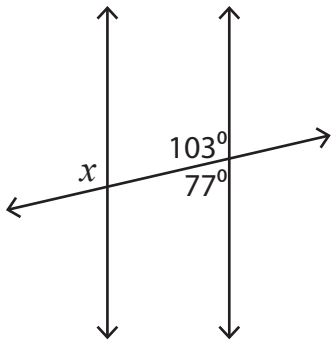

$x =$ _____

9)

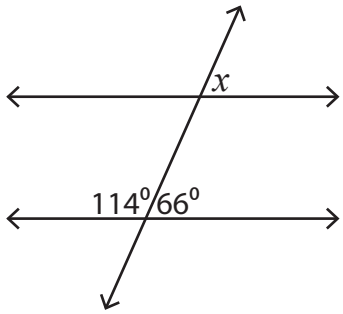

$x =$ _____