Angles in Parallel Lines

Find the value of x in each figure below where two parallel lines are cut by a transversal.

1)

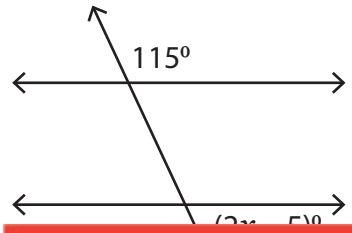

2)

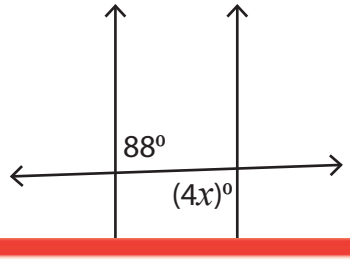

3)

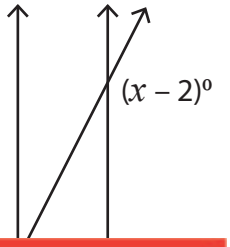

4)

Preview

Become a member to unlock unrestricted access to both printable and online worksheets.

www.tutoringhour.com

7)

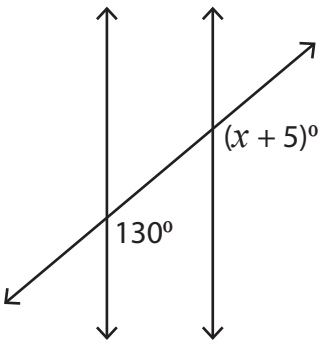

$x =$ _____

8)

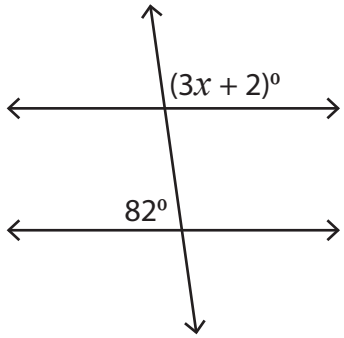

$x =$ _____

9)

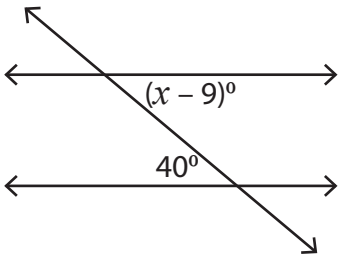

$x =$ _____