Types of Angles

Identify the type of angle formed by the hands of each clock as acute, right, obtuse, straight, reflex, or complete.

1)

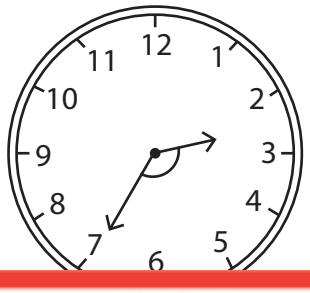

2)

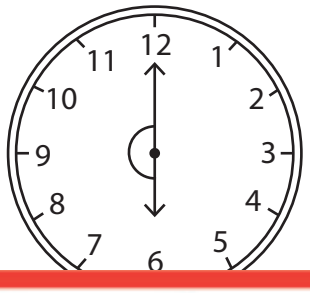

Preview

Become a member to unlock unrestricted access to both printable and online worksheets.

www.tutoringhour.com

3)

5)

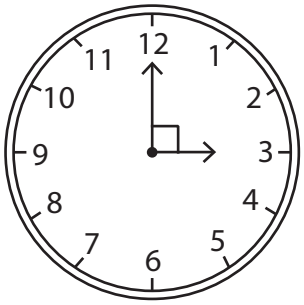

_____

6)

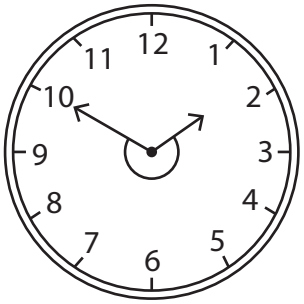

_____