Acute, Right, and Obtuse Angles

Identify the angle in each real-life object as acute, right, or obtuse.

1)

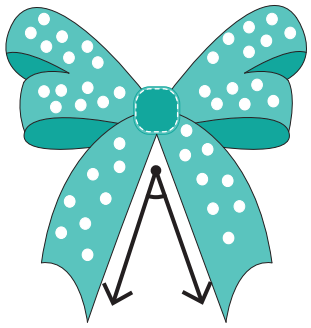

_____

2)

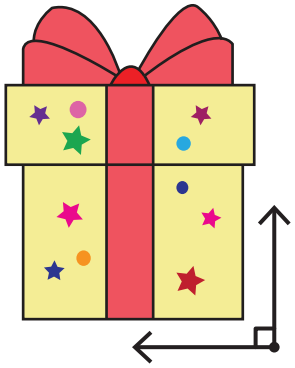

_____

3)

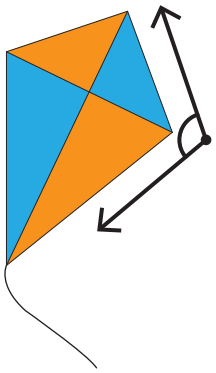

_____

4)

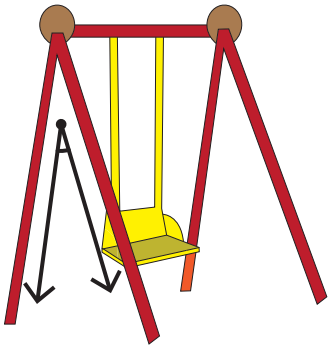

_____

5)

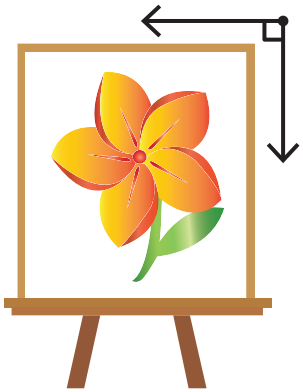

_____

6)

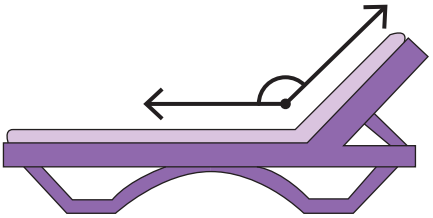

_____