Area of a Circle

Find the area of each circle. Express your answer in terms of π.

1)

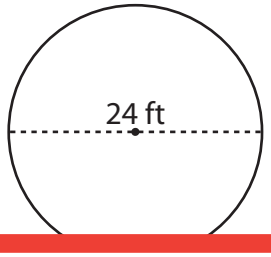

2)

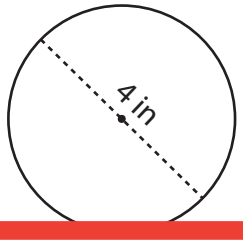

3)

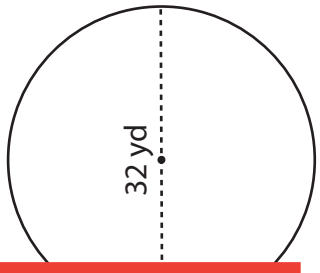

4)

Preview

Become a member to unlock unrestricted access to both printable and online worksheets.

www.tutoringhour.com

7)

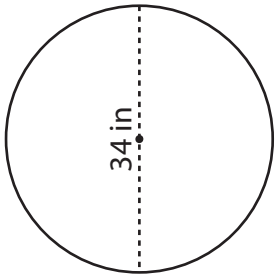

8)

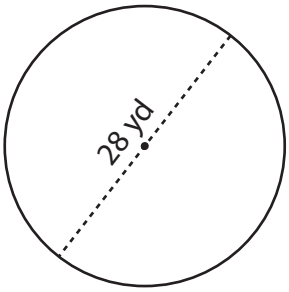

9)

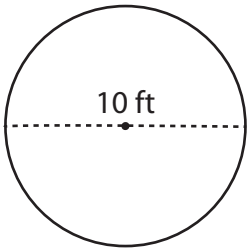