Area of Compound Figures

Find the area of the shaded region in each figure. Round your answer to two decimal places. (Use 3.14 for π.)

1)

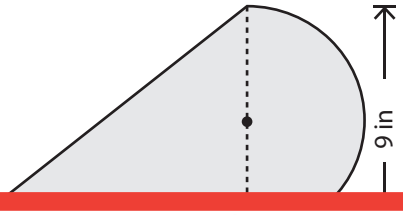

2)

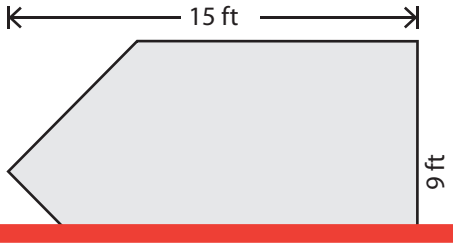

Preview

Become a member to unlock unrestricted access to both printable and online worksheets.

www.tutoringhour.com

3)

5)

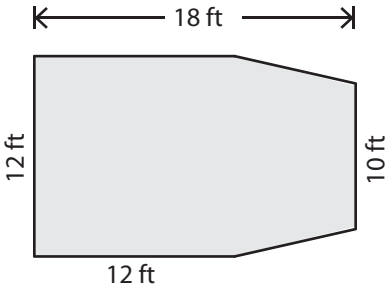

6)

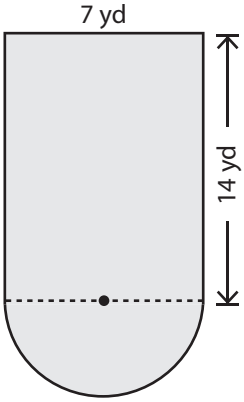