Area of Rectangular Paths

Find the area of each shaded region.

1)

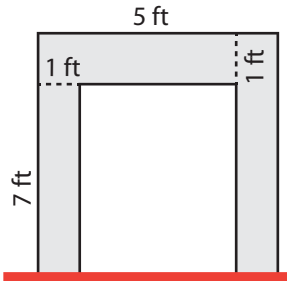

2)

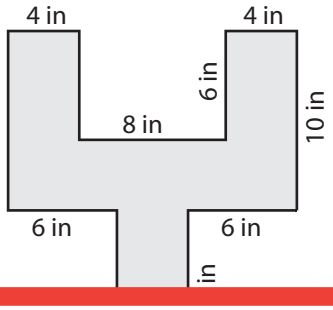

3)

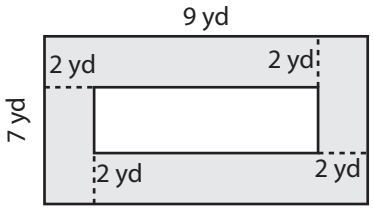

A

4)

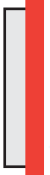

A

Preview

Become a member to unlock unrestricted access to both printable and online worksheets.

www.tutoringhour.com

7)

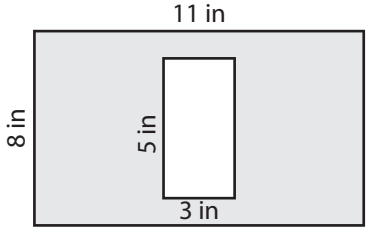

Area = _____

8)

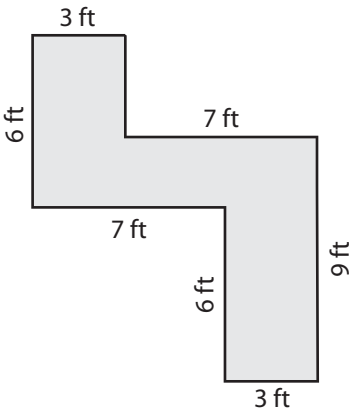

Area = _____

9)

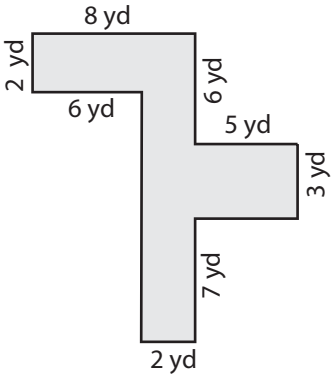

Area = _____