Area of Mixed Shapes

Find the area of each shape. (use π = 3.14)

1)

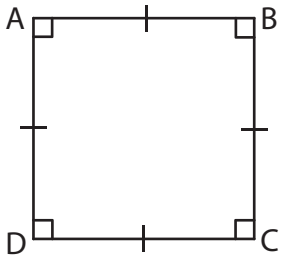

2)

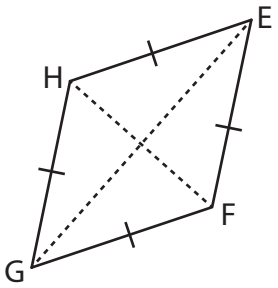

3)

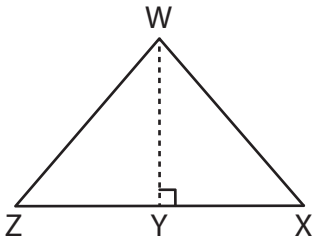

Preview

Become a member to unlock unrestricted access to both printable and online worksheets.

www.tutoringhour.com

4)

7)

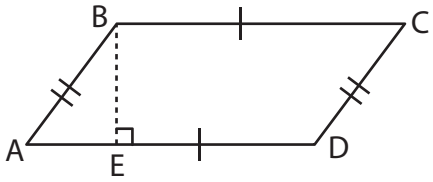

AD = 19 in, BE = 4 in

Area = _____

8)

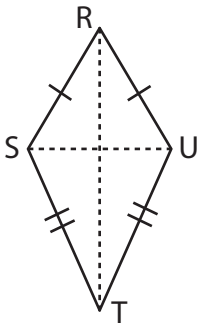

TR = 11 yd, SU = 6 yd

Area = _____

9)

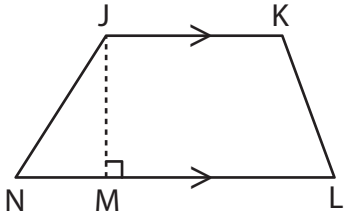

NL = 14 ft, JK = 9 ft, JM = 7 ft

Area = _____