Area of Mixed Shapes

Find the area of each shape. (use π = 3.14)

1)

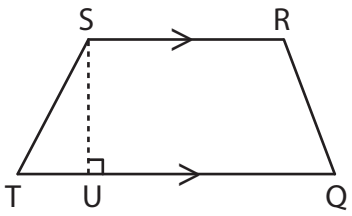

2)

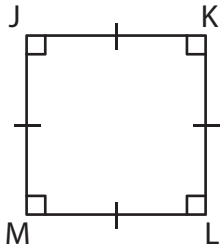

3)

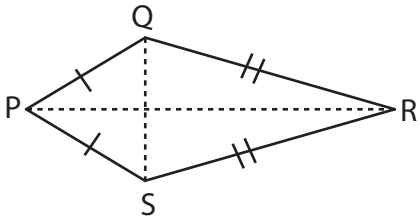

Preview

Become a member to unlock unrestricted access to both printable and online worksheets.

www.tutoringhour.com

4)

7)

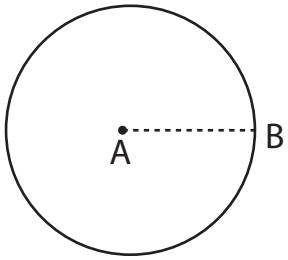

AB = 15 yd

Area = _____

8)

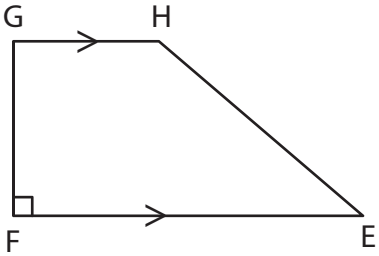

GH = 7 ft, FE = 18 ft, GF = 10 ft

Area = _____

9)

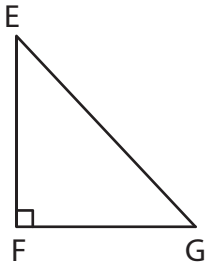

EF = 14 in, FG = 11 in

Area = _____