Area of Mixed Shapes

Find the area of each shape. (use π = 3.14)

1)

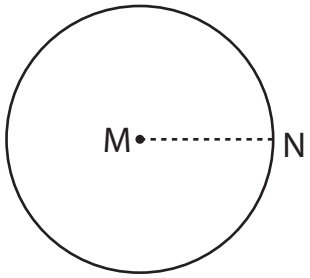

2)

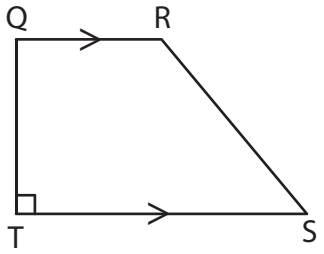

3)

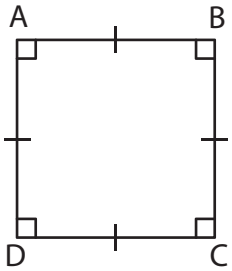

Ar

Preview

Become a member to unlock unrestricted access to both printable and online worksheets.

www.tutoringhour.com

4)

ft

Ar

7)

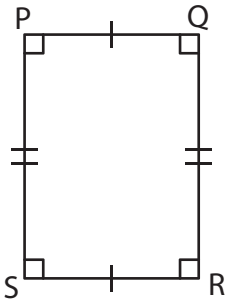

PS = 14 ft, SR = 10 ft

Area = _____

8)

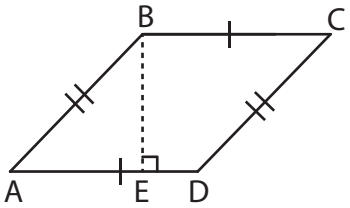

AD = 11 in, BE = 9 in

Area = _____

9)

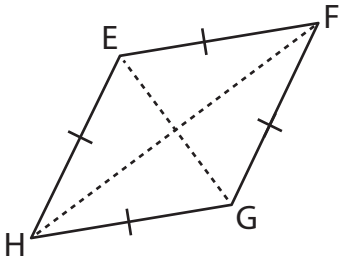

FH = 6 yd, GE = 3 yd

Area = _____