Area of a Quadrilateral

Find the area of each quadrilateral.

1)

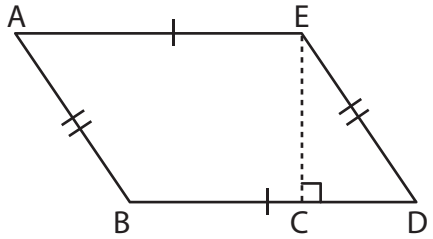

2)

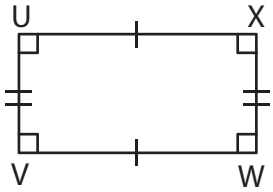

3)

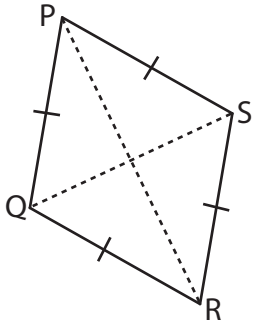

A

4 ft

Ar

4)

D

in,

Ar

Preview

Become a member to unlock unrestricted access to both printable and online worksheets.

www.tutoringhour.com

7)

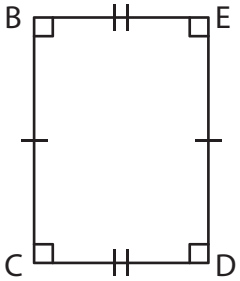

BC = 6.3 in, CD = 3.1 in

Area = _____

8)

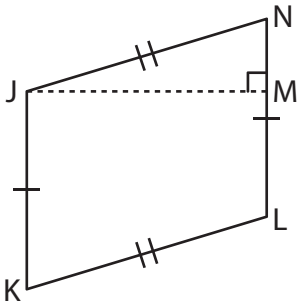

JK = 5.5 ft, JM = 12.3 ft

Area = _____

9)

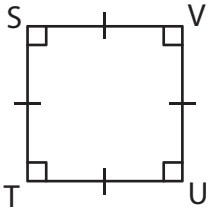

ST = 3.7 yd

Area = _____