Area of a Quadrilateral

Find the area of each quadrilateral.

1)

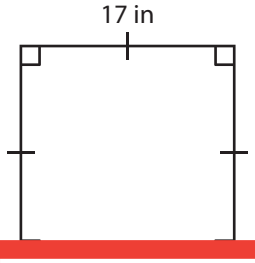

2)

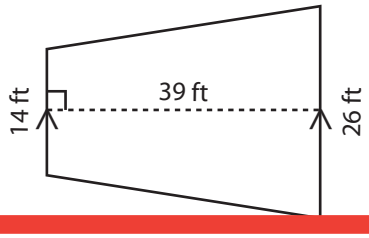

3)

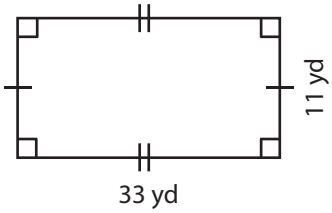

Ar

4)

Preview

Become a member to unlock unrestricted access to both printable and online worksheets.

www.tutoringhour.com

Ar

7)

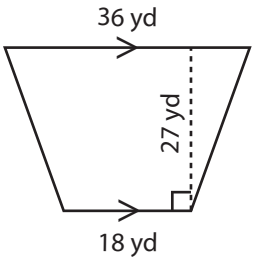

8)

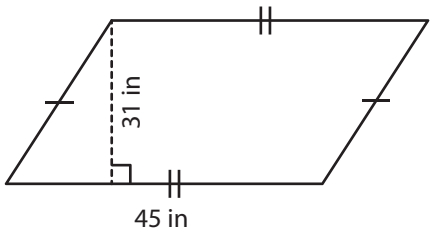

9)

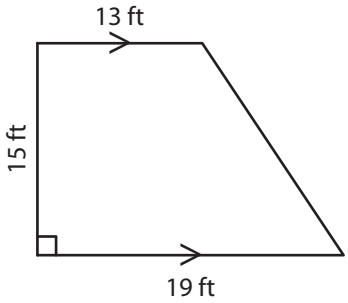

Area = _____

Area = _____

Area = _____