# Area of a Rectangle | Fractions

Find the area of each rectangle.

1)

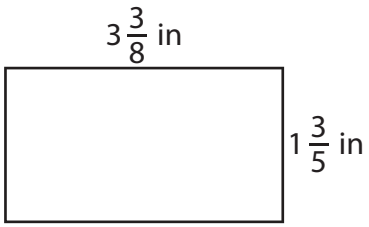


2)

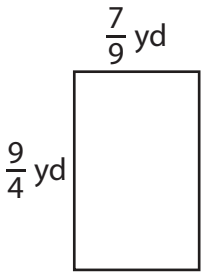


3)

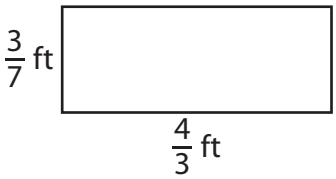


Ar

4)

Ar

Preview

Become a member to unlock unrestricted access to both printable and online worksheets.

www.tutoringhour.com

7)

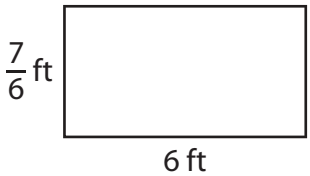


8)

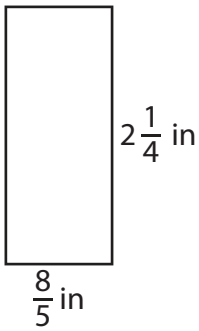


9)

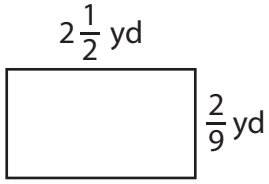


Area = _____

Area = _____

Area = _____