Rectangles | Area and Perimeter

Find the area and perimeter of each rectangle.

1)

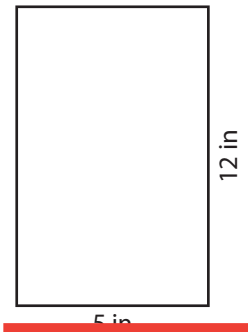

2)

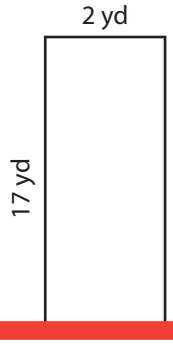

3)

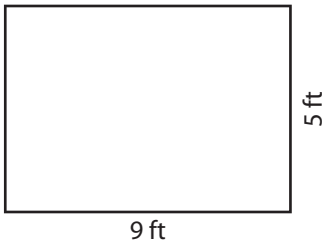

A

Perim

4)

8 yd

A

Perim

Preview

Become a member to unlock unrestricted access to both printable and online worksheets.

www.tutoringhour.com

7)

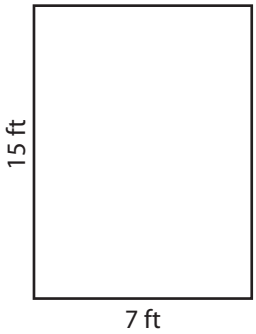

8)

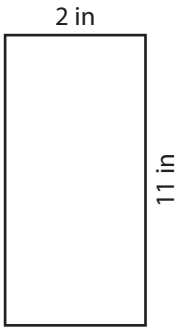

9)

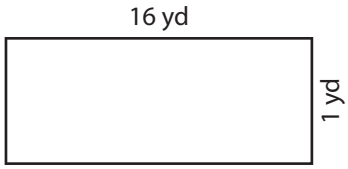

Area = _____ Area = _____ Area = _____

Perimeter = _____ Perimeter = _____ Perimeter = _____