Area of Rectilinear Figures

Find the area of the shaded region in each grid.

= 1 in^2

1)

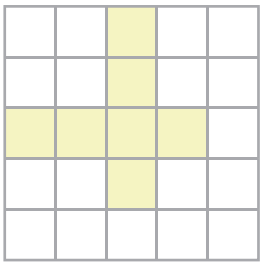

2)

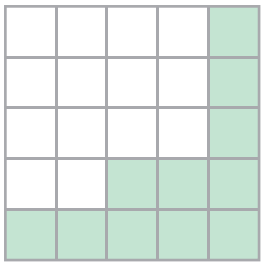

3)

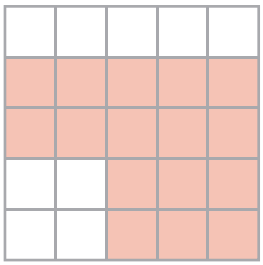

Area in^2

4)

Area in^2

7)

Preview

Become a member to unlock unrestricted access to both printable and online worksheets.

www.tutoringhour.com

Area = _____ in^2

Area = _____ in^2

Area = _____ in^2

10)

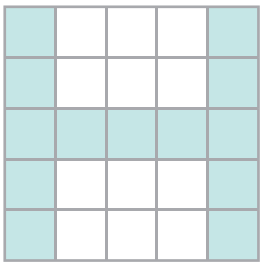

11)

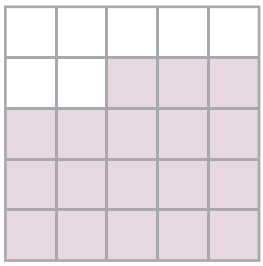

12)

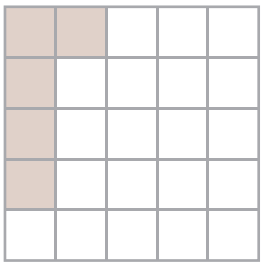

Area = _____ in^2

Area = _____ in^2

Area = _____ in^2