Area of a Square

Find the area of each square.

1)

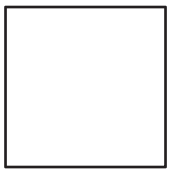

$\frac{2}{9}$ ft

2)

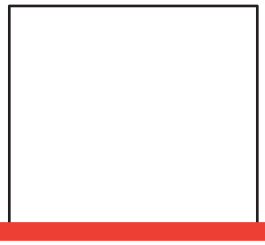

$2\frac{1}{2}$ in

3)

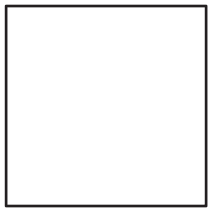

$\frac{8}{7}$ yd

Ar

4)

$1\frac{1}{6}$ ft

Ar

Preview

Become a member to unlock unrestricted access to both printable and online worksheets.

www.tutoringhour.com

7)

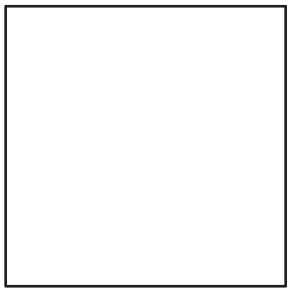

$1\frac{2}{5}$ yd

Area = _____

8)

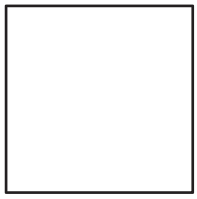

$\frac{5}{3}$ ft

Area = _____

9)

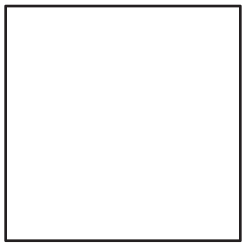

$\frac{9}{4}$ in

Area = _____