Trapezoid | Missing Dimension

Find x.

1)

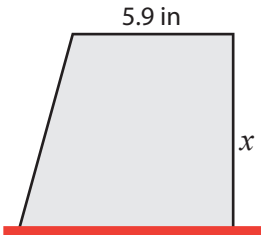

Area = 78.31 in^2

2)

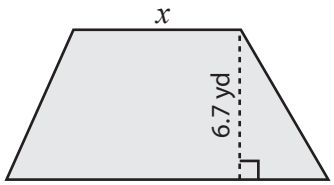

Area = 66.33 yd^2

3)

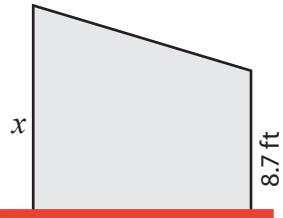

Area = 111.8 ft^2

Preview

Become a member to unlock unrestricted access to both printable and online worksheets.

www.tutoringhour.com

4) Ar

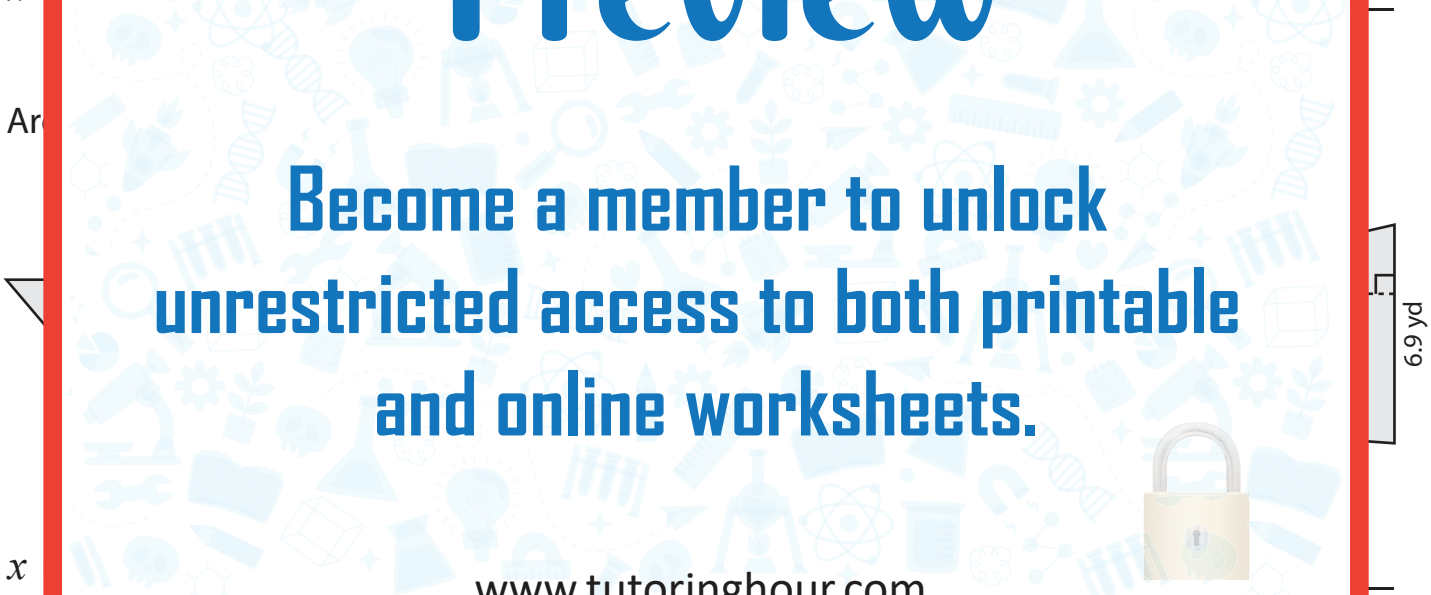

7)

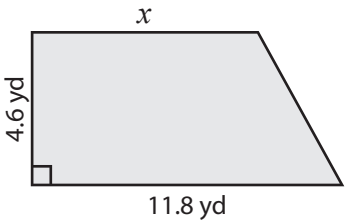

Area = 48.76 yd^2

x = _____

8)

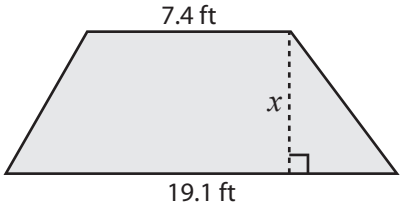

Area = 74.2 ft^2

x = _____

9)

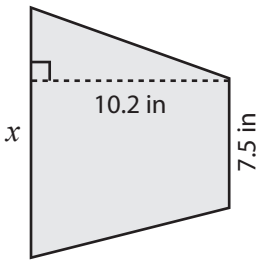

Area = 118.32 in^2

x = _____