Area of Triangles | Decimals

Find the area of each triangle. Round your answer to two decimal places.

1)

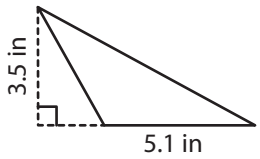

2)

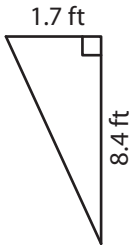

3)

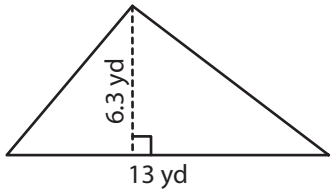

Preview

Become a member to unlock unrestricted access to both printable and online worksheets.

www.tutoringhour.com

4)

5)

6)

7) Fabian ordered a wall mirror in the shape of a triangle for his new home. If its base and height were 12.5 inches and 18.8 inches respectively, what was the area of the mirror?