Area of Triangles | Fractions

Find the area of each triangle.

1)

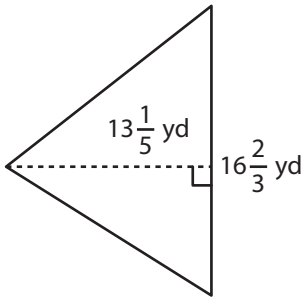

2)

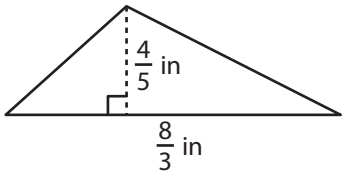

3)

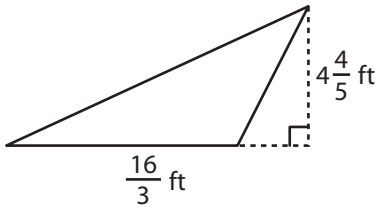

Preview

Become a member to unlock unrestricted access to both printable and online worksheets.

www.tutoringhour.com

4) W

5) W

6) S area of the piece if its base and height are $\frac{}{13}$ inches and $2\frac{}{6}$ inches respectively?

7) The base and height of a triangular clothes hanger are $\frac{35}{2}$ inches and $\frac{46}{5}$ inches respectively. Determine the area of the hanger.