Area of Triangles | Integers

Find the area of each triangle.

1)

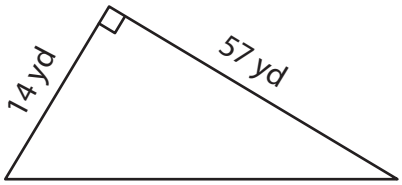

2)

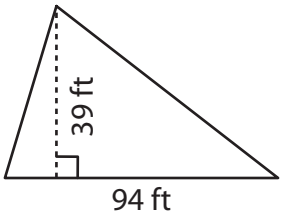

3)

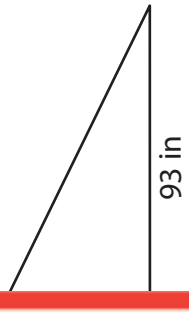

A

4)

A

Preview

Become a member to unlock unrestricted access to both printable and online worksheets.

www.tutoringhour.com

7)

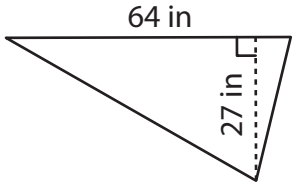

8)

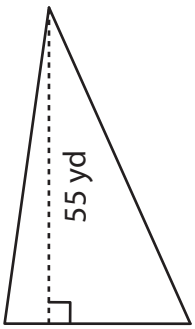

9)

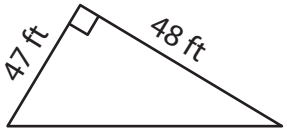

Area = _____

Area = _____

Area = _____