Area of Triangles

Find the base or height of each triangle.

1)

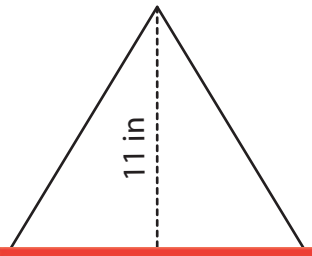

Area = 77 in^2

2)

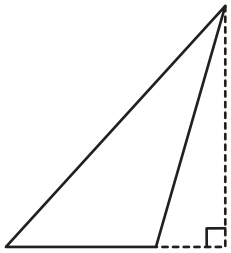

Area = 26 yd^2

3)

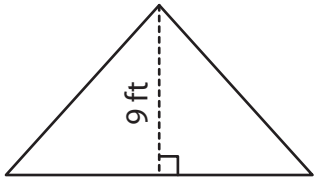

Area = 72 ft^2

4) Ar

H

7) T
4 square feet, and the height is 4 feet. Determine the base of the glass.

_____

8) Delilah bought a dreamcatcher in the shape of a triangle. The base of the dreamcatcher is 8 inches, and the area is 64 square inches. Find the height.

_____

Preview

Become a member to unlock unrestricted access to both printable and online worksheets.

www.tutoringhour.com