Area of Isosceles Triangles | Decimals

Find the area of each isosceles triangle. Round your answer to two decimal places.

1)

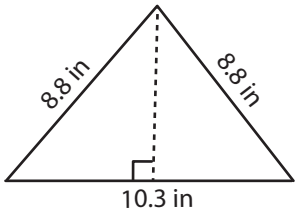

2)

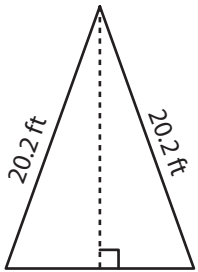

3)

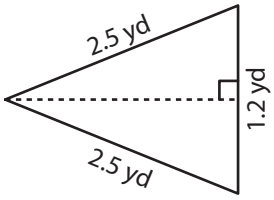

Preview

Become a member to unlock unrestricted access to both printable and online worksheets.

www.tutoringhour.com

4)

7)

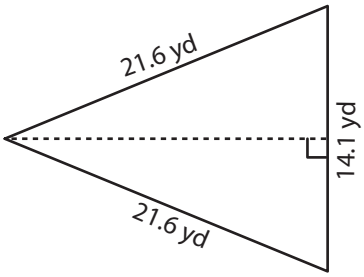

Area = _____

8)

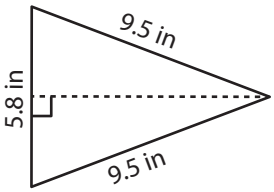

Area = _____

9)

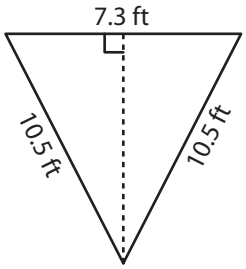

Area = _____